MASSACHUSETTS INSTITUTE OF TECHNOLOGY

**2.710 Optics** **Spring '09**

Problem Set #5 Posted Monday, March 30, 2009 — Due Wednesday, April 8, 2009

**1.**

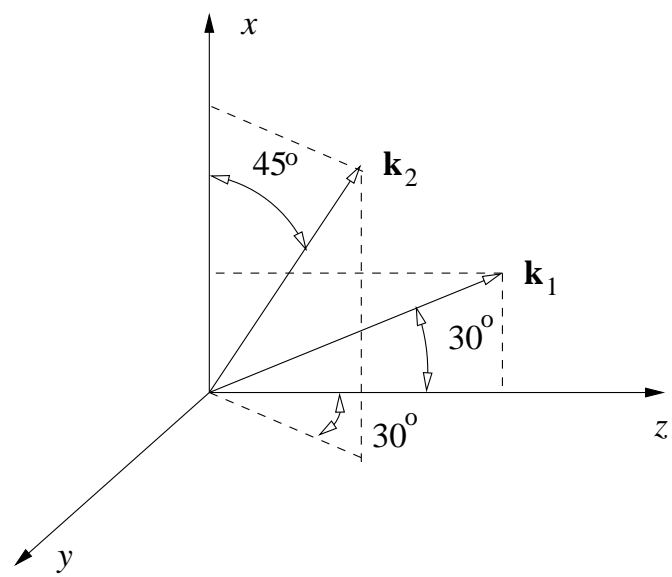

Figure A

Two plane waves of the same wavelength $\lambda$ are propagating along the directions of wave vectors $\mathbf{k}_1, \mathbf{k}_2$ as shown in the figure below.

**1.a)** Describe the interference pattern that would be observed on the plane $xy$.

**1.b)** Describe the interference pattern that would be observed on a plane parallel to $xy$ but one wavelength $\lambda$ away towards the positive $z$ direction.

**1.c)** Describe the interference pattern that would be observed on the plane $yz$.

**2.**

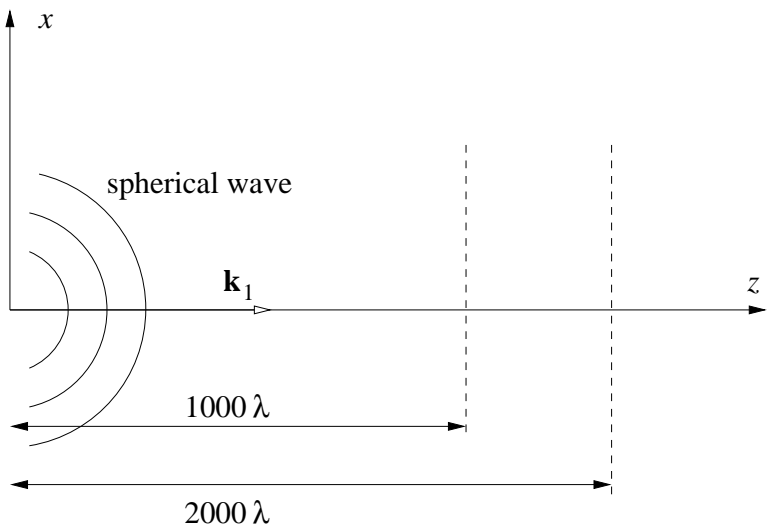

Figure B

A plane wave and a spherical wave, both of the same wavelength, are co-propagating as shown in figure B on the next page.

**2.a)** Describe the interference pattern that would be observed on a plane perpendicular to the $z$ axis at a distance of $1000\lambda$ away from the origin of the spherical wave.

**2.b)** Repeat for the plane located $2000\lambda$ away from the origin of the spherical wave.

**2.c)** What do you observe? Explain in physical terms.

**2.d)** What is the relationship between your result and a Michelson interferometer with a lens inserted in one of the two arms?

**3.**

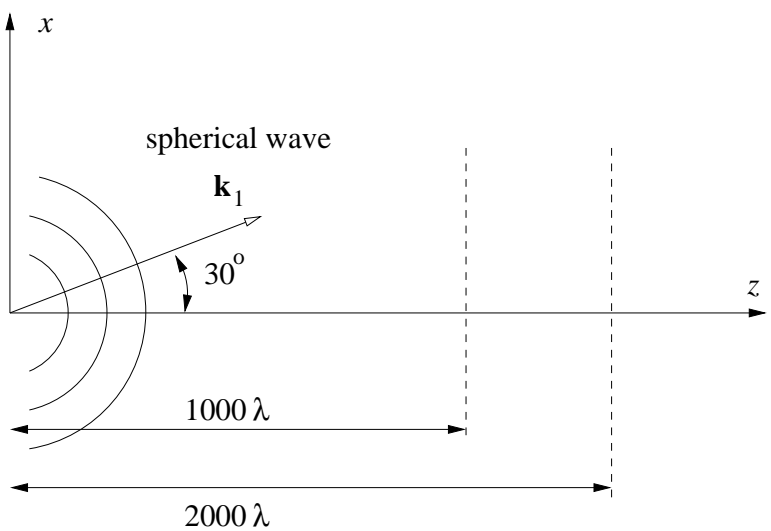

Figure C

Repeat the calculations of the previous problem for the case when the plane wave is propagating off-axis as shown in Figure C below. Explain the differences that you observe.

**4.**

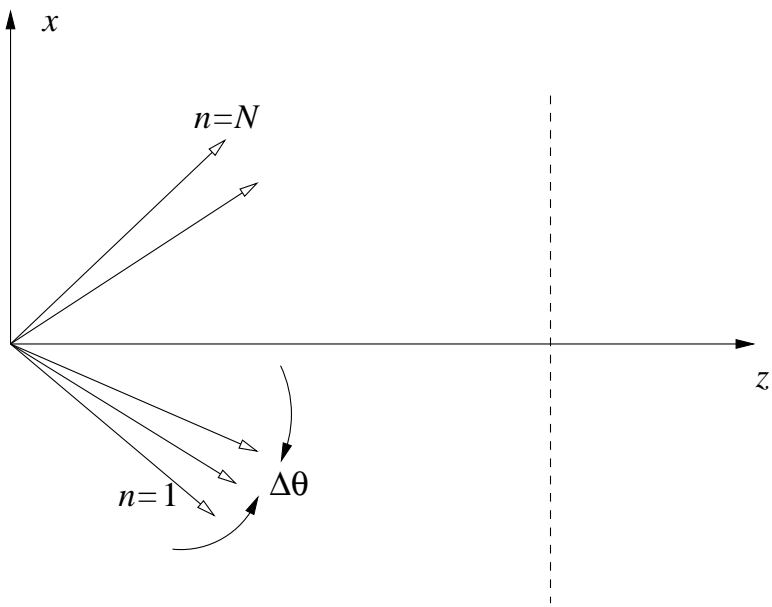

Figure D

A "fan" of $N$ plane waves are propagating symmetrically with respect to the $z$ axis, as shown in figure D below. The angular spacing between successive members of the fan is fixed and equal to $\Delta\theta$. Describe the interference pattern observed on a plane perpendicular to the $z$ axis.

**5.** Describe the interference pattern between two counter-propagating plane waves. This is also known as a "standing wave." Explain why.

MIT OpenCourseWare
http://ocw.mit.edu

2.71 / 2.710 Optics
Spring 2009

For information about citing these materials or our Terms of Use, visit: http://ocw.mit.edu/terms.