# 4. Line Integrals in the Plane

## 4A. Plane Vector Fields

**4A-1**

a) All vectors in the field are identical; continuously differentiable everywhere.
b) The vector at $P$ has its tail at $P$ and head at the origin; field is cont. diff. everywhere.
c) All vectors have unit length and point radially outwards; cont. diff. except at $(0,0)$.
d) Vector at $P$ has unit length, and the clockwise direction perpendicular to $OP$.

**4A-2** a) $a\,\mathbf{i} + b\,\mathbf{j}$ b) $\dfrac{x\,\mathbf{i} + y\,\mathbf{j}}{r^2}$ c) $f'(r)\dfrac{x\,\mathbf{i} + y\,\mathbf{j}}{r}$

**4A-3** a) $\mathbf{i} + 2\,\mathbf{j}$ b) $-r(x\,\mathbf{i} + y\,\mathbf{j})$ c) $\dfrac{y\,\mathbf{i} - x\,\mathbf{j}}{r^3}$ d) $f(x,y)(\mathbf{i} + \mathbf{j})$

**4A-4** $k \cdot \dfrac{-y\,\mathbf{i} + x\,\mathbf{j}}{r^2}$

## 4B. Line Integrals in the Plane

**4B-1**

a) On $C_1$: $y = 0,\ dy = 0$; therefore $\displaystyle\int_{C_1} (x^2 - y)\,dx + 2x\,dy = \int_{-1}^{1} x^2\,dx = \frac{x^3}{3}\Big]_{-1}^{1} = \frac{2}{3}.$

On $C_2$: $y = 1 - x^2,\ dy = -2x\,dx$; $\displaystyle\int_{C_2} (x^2 - y)\,dx + 2x\,dy = \int_{-1}^{1} (2x^2 - 1)\,dx - 4x^2\,dx$

$$= \int_{-1}^{1} (-2x^2 - 1)\,dx = -\left[\frac{2}{3}x^3 + x\right]_{-1}^{1} = -\frac{4}{3} - 2 = -\frac{10}{3}.$$

b) $C$: use the parametrization $x = \cos t,\ y = \sin t$; then $dx = -\sin t\,dt,\ dy = \cos t\,dt$

$$\int_C xy\,dx - x^2\,dy = \int_{\pi/2}^{0} -\sin^2 t\cos t\,dt - \cos^2 t\cos t\,dt = -\int_{\pi/2}^{0} \cos t\,dt = -\sin t\Big]_{\pi/2}^{0} = 1.$$

c) $C = C_1 + C_2 + C_3$; $C_1 : x = dx = 0$; $C_2 :\ y = 1 - x$; $C_3 : y = dy = 0$

$$\int_C y\,dx - x\,dy \;=\; \int_{C_1} 0 + \int_0^1 (1-x)dx - x(-dx) + \int_{C_3} 0 \;=\; \int_0^1 dx \;=\; 1.$$

d) $C : x = 2\cos t,\ y = \sin t$; $dx = -2\sin t\,dt$ $\displaystyle\int_C y\,dx = \int_0^{2\pi} -2\sin^2 t\,dt = -2\pi.$

e) $C :\ x = t^2,\ y = t^3$; $dx = 2t\,dt,\ dy = 3t^2\,dt$

$$\int_C 6y\,dx + x\,dy = \int_1^2 6t^3(2t\,dt) + t^2(3t^2\,dt) = \int_1^2 (15t^4)\,dt = 3t^5\Big]_1^2 = 3 \cdot 31.$$

f) $\displaystyle\int_C (x+y)dx + xy\,dy = \int_{C_1} 0 + \int_0^1 (x+2)dx = \frac{x^2}{2} + 2x\Big]_0^1 = \frac{5}{2}.$

**4B-2** a) The field $\mathbf{F}$ points radially outward, the unit tangent $\mathbf{t}$ to the circle is always perpendicular to the radius; therefore $\mathbf{F}\cdot\mathbf{t} = 0$ and $\int_C \mathbf{F}\cdot d\mathbf{r} = \int_C \mathbf{F}\cdot\mathbf{t}\,ds = 0$

b) The field $\mathbf{F}$ is always tangent to the circle of radius $a$, in the clockwise direction, and of magnitude $a$. Therefore $\mathbf{F} = -a\mathbf{t}$, so that $\int_C \mathbf{F}\cdot d\mathbf{r} = \int_C \mathbf{F}\cdot\mathbf{t}\,ds = -\int_C a\,ds = -2\pi a^2$.

**4B-3** a) maximum if $C$ is in the direction of the field: $C = \dfrac{\mathbf{i}+\mathbf{j}}{\sqrt{2}}$

b) minimum if $C$ is in the opposite direction to the field: $C = -\dfrac{\mathbf{i}+\mathbf{j}}{\sqrt{2}}$

c) zero if $C$ is perpendicular to the field: $C = \pm\dfrac{\mathbf{i}-\mathbf{j}}{\sqrt{2}}$

d) max $= \sqrt{2}$, min $= -\sqrt{2}$: by (a) and (b), for the max or min $\mathbf{F}$ and $C$ have respectively the same or opposite constant direction, so $\int_C \mathbf{F}\cdot d\mathbf{r} = \pm|\mathbf{F}|\cdot|C| = \pm\sqrt{2}$.

## 4C. Gradient Fields and Exact Differentials

**4C-1** a) $\mathbf{F} = \nabla f = 3x^2y\,\mathbf{i} + (x^3+3y^2)\,\mathbf{j}$

b) (i) Using $y$ as parameter, $C_1$ is: $x = y^2,\ y = y$; thus $dx = 2y\,dy$, and

$$\int_{C_1} \mathbf{F}\cdot d\mathbf{r} = \int_{-1}^{1} 3(y^2)^2 y\cdot 2y\,dy + [(y^2)^3+3y^2]\,dy = \int_{-1}^{1}(7y^6+3y^2)\,dy = (y^7+y^3)\Big]_{-1}^{1} = 4.$$

b) (ii) Using $y$ as parameter, $C_2$ is: $x = 1,\ y = y$; thus $dx = 0$, and

$$\int_{C_2} \mathbf{F}\cdot d\mathbf{r} = \int_{-1}^{1}(1+3y^2)\,dy = (y+y^3)\Big]_{-1}^{1} = 4.$$

b) (iii) By the Fundamental Theorem of Calculus for line integrals,

$$\int_C \nabla f\cdot d\mathbf{r} = f(B) - f(A).$$

Here $A = (1,-1)$ and $B = (1,1)$, so that $\displaystyle\int_C \nabla f\cdot d\mathbf{r} = (1+1)-(-1-1) = 4$.

**4C-2** a) $\mathbf{F} = \nabla f = (xye^{xy}+e^{xy})\,\mathbf{i} + (x^2e^{xy})\,\mathbf{j}$ .

b) (i) Using $x$ as parameter, $C$ is: $x = x,\ y = 1/x$, so $dy = -dx/x^2$, and so

$$\int_C \mathbf{F}\cdot d\mathbf{r} = \int_1^0 (e+e)\,dx + (x^2e)(-dx/x^2) = (2ex-ex)\Big]_1^0 = -e.$$

b) (ii) Using the F.T.C. for line integrals, $\displaystyle\int_C \mathbf{F}\cdot d\mathbf{r} = f(1,1)-f(0,\infty) = 0-e = -e$.

**4C-3** a) $\mathbf{F} = \nabla f = (\cos x\cos y)\,\mathbf{i} - (\sin x\sin y)\,\mathbf{j}$ .

b) Since $\displaystyle\int_C \mathbf{F}\cdot d\mathbf{r}$ is path-independent, for any $C$ connecting $A:(x_0,y_0)$ to $B:(x_1,y_1)$, we have by the F.T.C. for line integrals,

$$\int_C \mathbf{F}\cdot d\mathbf{r} = \sin x_1\cos y_1 - \sin x_0\cos y_0$$

This difference on the right-hand side is maximized if $\sin x_1\cos y_1$ is maximized, and $\sin x_0\cos y_0$ is minimized. Since $|\sin x\cos y| = |\sin x||\cos y| \le 1$, the difference on the right hand side has a maximum of 2, attained when $\sin x_1\cos y_1 = 1$ and $\sin x_0\cos y_0 = -1$.

(For example, a $C$ running from $(-\pi/2,0)$ to $(\pi/2,0)$ gives this maximum value.)

**4C-5** a) $\mathbf{F}$ is a gradient field only if $M_y = N_x$, that is, if $2y = ay$, so $a = 2$.

By inspection, the potential function is $f(x,y) = xy^2 + x^2 + c$; you can check that $\mathbf{F} = \nabla f$.

b) The equation $M_y = N_x$ becomes $e^{x+y}(x+a) = xe^{x+y} + e^{x+y}$, which $= e^{x+y}(x+1)$. Therefore $a = 1$.

To find the potential function $f(x,y)$, using Method 2 we have

$f_x = e^y e^x(x+1) \;\Rightarrow\; f(x,y) = e^y x e^x + g(y)$.

Differentiating, and comparing the result with $N$, we find

$f_y = e^y x e^x + g'(y) = xe^{x+y}$; therefore $g'(y) = 0$, so $g(y) = c$ and $f(x,y) = x\,e^{x+y} + c$.

**4C-6** a) $ydx - xdy$ is not exact, since $M_y = 1$ but $N_x = -1$.

b) $y(2x+y)\,dx + x(2y+x)\,dy$ is exact, since $M_y = 2x + 2y = N_x$.

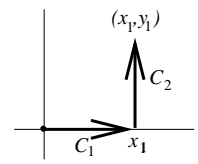


Using Method 1 to find the potential function $f(x,y)$, we calculate the line integral over the standard broken line path shown, $C = C_1 + C_2$.

$$f(x_1,y_1) = \int_C \mathbf{F}\cdot d\mathbf{r} = \int_{(0,0)}^{(x_1,y_1)} y(2x+y)\,dx + x(2y+x)\,dy.$$

On $C_1$ we have $y = 0$ and $dy = 0$, so $\displaystyle\int_{C_1} \mathbf{F}\cdot d\mathbf{r} = 0$.

On $C_2$, we have $x = x_1$ and $dx = 0$, so $\displaystyle\int_{C_2} \mathbf{F}\cdot d\mathbf{r} = \int_0^{y_1} x_1(2y + x_1)\,dx = x_1y_1^2 + x_1^2y_1$.

Therefore, $f(x,y) = x^2y + xy^2$; to get all possible functions, add $+c$ .

## 4D. Green's Theorem

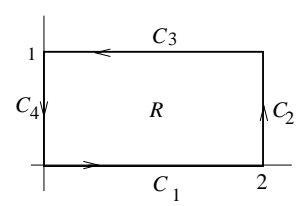

**4D-1** a) Evaluating the line integral first, we have $C:\ x = \cos t,\ y = \sin t$, so

$$\oint_C 2y\,dx + x\,dy = \int_0^{2\pi} (-2\sin^2 t + \cos^2 t)\,dt = \int_0^{2\pi} (1 - 3\sin^2 t)\,dt = t - 3\left(\frac{t}{2} - \frac{\sin 2t}{4}\right)\Bigg]_0^{2\pi} = -\pi.$$

For the double integral over the circular region $R$ inside the $C$, we have

$$\iint_R (N_x - M_y)\,dA = \iint_R (1-2)\,dA = -\text{ area of } R = -\pi.$$

b) Evaluating the line integral, over the indicated path $C = C_1 + C_2 + C_3 + C_4$,

$$\oint_C x^2dx + x^2dy = \int_0^2 x^2dx + \int_0^1 4\,dy + \int_2^0 x^2dx + \int_1^0 0\,dy \;=\; 4,$$

since the first and third integrals cancel, and the fourth is 0.

For the double integral over the rectangle $R$,

$$\iint_R 2x\,dA = \int_0^2\int_0^1 2x\,dydx = x^2\Big]_0^2 = 4.$$

c) Evaluating the line integral over $C = C_1 + C_2$, we have

$$C_1: \ x = x, \ y = x^2; \ \int_{C_1} xy\,dx + y^2 dy = \int_0^1 x \cdot x^2 dx + x^4 \cdot 2x\,dx = \frac{x^4}{4} + \frac{x^6}{3}\Big]_0^1 = \frac{7}{12}$$

$$C_2: \ x = x, \ y = x; \ \int_{C_2} xy\,dx + y^2 dy = \int_1^0 (x^2 dx + x^2 dx) = \frac{2}{3}x^3\Big]_1^0 = -\frac{2}{3}.$$

Therefore, $\displaystyle\oint_C xy\,dx + y^2 dy = \frac{7}{12} - \frac{2}{3} = -\frac{1}{12}.$

Evaluating the double integral over the interior $R$ of $C$, we have

$$\iint_R -x\,dA = \int_0^1 \int_{x^2}^x -x\,dydx;$$

evaluating: Inner: $\displaystyle -xy\Big]_{y=x^2}^{y=x} = -x^2 + x^3$; Outer: $\displaystyle -\frac{x^3}{3} + \frac{x^4}{4}\Big]_0^1 = -\frac{1}{3} + \frac{1}{4} = -\frac{1}{12}.$

**4D-2** By Green's theorem, $\displaystyle\oint_C 4x^3 y\,dx + x^4\,dy = \iint (4x^3 - 4x^3)\,dA = 0.$

This is true for every closed curve $C$ in the plane, since $M$ and $N$ have continuous derivatives for all $x, y$.

**4D-3** We use the symmetric form for the integrand since the parametrization of the curve does not favor $x$ or $y$; this leads to the easiest calculation.

$$\text{Area} = \frac{1}{2}\oint_C -y\,dx + x\,dy = \frac{1}{2}\int_0^{2\pi} 3\sin^4 t\cos^2 t\,dt + 3\sin^2 t\cos^4 t\,dt = \frac{3}{2}\int_0^{2\pi} \sin^2 t\cos^2 t\,dt$$

Using $\sin^2 t\cos^2 t = \frac{1}{4}(\sin 2t)^2 = \frac{1}{4}\cdot\frac{1}{2}(1 - \cos 4t)$, the above $\displaystyle = \frac{3}{8}\left(\frac{t}{2} - \frac{\sin 4t}{8}\right)_0^{2\pi} = \frac{3\pi}{8}.$

**4D-4** By Green's theorem, $\displaystyle\oint_C -y^3 dx + x^3 dy = \iint_R (3x^2 + 3y^2)\,dA > 0$, since the integrand is always positive outside the origin.

**4D-5** Let $C$ be a square, and $R$ its interior. Using Green's theorem,

$$\oint_C xy^2 dx + (x^2 y + 2x)\,dy = \iint_R (2xy + 2 - 2xy)\,dA = \iint_R 2\,dA = 2(\text{area of } R).$$

## 4E. Two-dimensional Flux

**4E-1** The vector $\mathbf{F}$ is the velocity vector for a rotating disc; it is at each point tangent to the circle centered at the origin and passing through that point.

a) Since $\mathbf{F}$ is tangent to the circle, $\mathbf{F}\cdot\mathbf{n} = 0$ at every point on the circle, so the flux is 0.

b) $\mathbf{F} = x\,\mathbf{j}$ at the point $(x, 0)$ on the line. So if $x_0 > 0$, the flux at $x_0$ has the same magnitude as the flux at $-x_0$ but the opposite sign, so the net flux over the line is 0.

c) $\mathbf{n} = -\mathbf{j}$, so $\mathbf{F}\cdot\mathbf{n} = x\,\mathbf{j}\cdot -\mathbf{j} = -x$. Thus $\displaystyle\int \mathbf{F}\cdot\mathbf{n}\,ds = \int_0^1 -x\,dx = -\frac{1}{2}.$

**4E-2** All the vectors of $\mathbf{F}$ have length $\sqrt{2}$ and point northeast. So the flux across a line segment $C$ of length 1 will be

a) maximal, if $C$ points northwest;
b) minimal, if $C$ point southeast;
c) zero, if $C$ points northeast or southwest;
d) $-1$, if $C$ has the direction and magnitude of $\mathbf{i}$ or $-\mathbf{j}$; the corresponding normal vectors are then respectively $-\mathbf{j}$ and $-\mathbf{i}$, by convention, so that $\mathbf{F}\cdot\mathbf{n} = (\mathbf{i}+\mathbf{j})\cdot -\mathbf{j} = -1$. or $(\mathbf{i}+\mathbf{j})\cdot -\mathbf{i} = -1$.
e) respectively $\sqrt{2}$ and $-\sqrt{2}$, since the angle $\theta$ between $\mathbf{F}$ and $n$ is respectively 0 and $\pi$, so that respectively $\mathbf{F}\cdot\mathbf{n} = |\mathbf{F}|\cos\theta = \pm\sqrt{2}$.

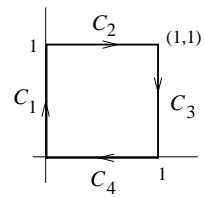

**4E-3** $\displaystyle\int_C M\,dy - N\,dx = \int_C x^2 dy - xy\,dx = \int_0^1 (t+1)^2 2t\,dt - (t+1)t^2\,dt$

$$= \int_0^1 (t^3+3t^2+2t)\,dt = \frac{t^4}{4}+t^3+t^2\Big]_0^1 = \frac{9}{4}.$$

**4E-4** Taking the curve $C = C_1 + C_2 + C_3 + C_4$ as shown,

$$\int_C x\,dy - y\,dx = \int_{C_1} 0 + \int_0^1 -dx + \int_1^0 dy + \int_{C_4} 0 = -2.$$

**4E-5** Since $\mathbf{F}$ and $\mathbf{n}$ both point radially outwards, $\mathbf{F}\cdot\mathbf{n} = |\mathbf{F}| = a^m$, at every point of the circle $C$ of radius $a$ centered at the origin.

a) The flux across $C$ is $a^m \cdot 2\pi a = 2\pi a^{m+1}$.
b) The flux will be independent of $a$ if $m = -1$.

## 4F. Green's Theorem in Normal Form

**4F-1** a) both are 0 b) div $\mathbf{F} = 2x+2y$; curl $\mathbf{F} = 0$ c) div $\mathbf{F} = x+y$; curl $\mathbf{F} = y-x$

**4F-2** a) div $\mathbf{F} = (-\omega y)_x + (\omega x)_y = 0$; curl $\mathbf{F} = (\omega x)_x - (-\omega y)_y = 2\omega$.

b) Since $\mathbf{F}$ is the velocity field of a fluid rotating with constant angular velocity (like a rigid disc), there are no sources or sinks: fluid is not being added to or subtracted from the flow at any point.

c) A paddlewheel placed at the origin will clearly spin with the same angular velocity $\omega$ as the rotating fluid, so by Notes V4,(11), the curl should be $2\omega$ at the origin. (It is much less clear that the curl is $2\omega$ at all other points as well.)

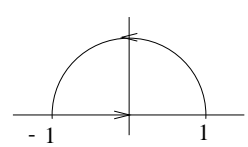

**4F-3** The line integral for flux is $\displaystyle\int_C x\,dy - y\,dx$; its value is 0 on any segment of the $x$-axis since $y = dy = 0$; on the upper half of the unit semicircle (oriented counterclockwise), $\mathbf{F}\cdot\mathbf{n} = 1$, so the flux is the length of the semicircle: $\pi$.

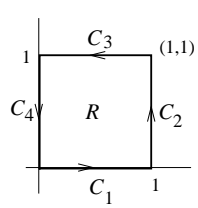

Letting $R$ be the region inside $C$, $\displaystyle\iint_R \text{div}\,\mathbf{F}\,dA = \iint_R 2\,dA = 2(\pi/2) = \pi.$

**4F-4** For the flux integral $\displaystyle\oint_C x^2 dy - xy\,dx$ over $C = C_1 + C_2 + C_3 + C_4$,

we get for the four sides respectively $\displaystyle\int_{C_1} 0 + \int_0^1 dy + \int_1^0 -x\,dx + \int_{C_4} 0 = \frac{3}{2}.$

For the double integral, $\displaystyle\iint_R \operatorname{div}\mathbf{F}\,dA = \iint_R 3x\,dA = \int_0^1\int_0^1 3x\,dydx = \frac{3}{2}x^2\Big]_0^1 = \frac{3}{2}.$

**4F-5** $r = (x^2+y^2)^{1/2} \;\Rightarrow\; r_x = \frac{1}{2}(x^2+y^2)^{-1/2}\cdot 2x = \dfrac{x}{r}$; by symmetry, $r_y = \dfrac{y}{r}$.

To calculate div $\mathbf{F}$, we have $M = r^n x$ and $N = r^n y$; therefore by the chain rule, and the above values for $r_x$ and $r_y$, we have

$$M_x = r^n + nr^{n-1}x\cdot\frac{x}{r} = r^n + n\,r^{n-2}x^2; \quad \text{similarly (or by symmetry)},$$
$$N_y = r^n + nr^{n-1}y\cdot\frac{y}{r} = r^n + n\,r^{n-2}y^2, \qquad \text{so that}$$
$$\operatorname{div}\mathbf{F} = M_x + N_y = 2r^n + nr^{n-2}(x^2+y^2) = r^n(2+n), \text{ which } = 0 \text{ if } n=-2.$$

To calculate curl $\mathbf{F}$, we have by the chain rule

$$N_x = nr^{n-1}\cdot\frac{x}{r}\cdot y; \quad M_y = nr^{n-1}\cdot\frac{y}{r}\cdot x, \quad \text{so that curl } \mathbf{F} = N_x - M_y = 0, \text{ for all } n.$$

## 4G. Simply-connected Regions

**4G-1** Hypotheses: the region $R$ is simply connected, $\mathbf{F} = M\,\mathbf{i} + N\,\mathbf{j}$ has continuous derivatives in $R$, and curl $\mathbf{F} = 0$ in $R$.

Conclusion: $\mathbf{F}$ is a gradient field in $R$ (or, $M\,dx + N\,dy$ is an exact differential).

a) curl $\mathbf{F} = 2y - 2y = 0$, and $R$ is the whole $xy$-plane. Therefore $\mathbf{F} = \nabla f$ in the plane.

b) curl $\mathbf{F} = -y\sin x - x\sin y \neq 0$, so the differential is not exact.

c) curl $\mathbf{F} = 0$, but $R$ is the exterior of the unit circle, which is not simply-connected; criterion fails.

d) curl $\mathbf{F} = 0$, and $R$ is the interior of the unit circle, which is simply-connected, so the differential is exact.

e) curl $\mathbf{F} = 0$ and $R$ is the first quadrant, which is simply-connected, so $\mathbf{F}$ is a gradient field.

**4G-2** a) $f(x,y) = xy^2 + 2x$ b) $f(x,y) = \frac{2}{3}x^{3/2} + \frac{2}{3}y^{3/2}$

c) Using Method 1, we take the origin as the starting point and use the straight line to $(x_1, y_1)$ as the path $C$. In polar coordinates, $x_1 = r_1\cos\theta_1,\ y_1 = r_1\sin\theta_1$; we use $r$ as the parameter, so the path is $C: x = r\cos\theta_1,\ y = r\sin\theta_1,\ 0 \le r \le r_1$. Then

$$f(x_1,y_1) = \int_C \frac{x\,dx + y\,dy}{\sqrt{1-r^2}} = \int_0^{r_1} \frac{r\cos^2\theta_1 + r\sin^2\theta_1}{\sqrt{1-r^2}}\,dr$$
$$= \int_0^{r_1} \frac{r}{\sqrt{1-r^2}}dr = -\sqrt{1-r^2}\Big]_0^{r_1} = -\sqrt{1-{r_1}^2} + 1.$$

Therefore, $\dfrac{x\,dx + y\,dy}{\sqrt{1-r^2}} = d(-\sqrt{1-r^2})$.

Another approach: $x\,dx + y\,dy = \frac{1}{2}d(r^2)$; therefore $\dfrac{x\,dx + y\,dy}{\sqrt{1-r^2}} = \dfrac{1}{2}\dfrac{d(r^2)}{\sqrt{1-r^2}} = d(-\sqrt{1-r^2})$.
(Think of $r^2$ as a new variable $u$, and integrate.)

**4G-3** By Example 3 in Notes V5, we know that $\mathbf{F} = \dfrac{x\,\mathbf{i} + y\,\mathbf{j}}{r^3} = \nabla\left(-\dfrac{1}{r}\right)$.

Therefore, $\displaystyle\int_{(1,1)}^{(3,4)} = -\frac{1}{r}\Big]_{\sqrt{2}}^{5} = \frac{1}{\sqrt{2}} - \frac{1}{5}$.

**4G-4** By Green's theorem $\displaystyle\oint_C xy\,dx + x^2\,dy = \iint_R x\,dA$.

For any plane region of density 1, we have $\iint_R x\,dA = \bar{x}\cdot(\text{area of } R)$, where $\bar{x}$ is the $x$-component of its center of mass. Since our region is symmetric with respect to the $y$-axis, its center of mass is on the $y$-axis, hence $\bar{x} = 0$ and so $\iint_R x\,dA = 0$.

**4G-5**

a) yes
b) no (a circle surrounding the line segment lies in $R$, but its interior does not)
c) yes (no finite curve could surround the entire positive $x$-axis)
d) no (the region does not consist of one connected piece)
e) yes if $\theta_0 < 2\pi$; no if $\theta_0 \geq 2\pi$, since then $R$ is the plane with $(0,0)$ removed
f) no (a circle between the two boundary circles lies in $R$, but its interior does not)
g) yes

**4G-6**

a) continuously differentiable for $x, y > 0$; thus $R$ is the first quadrant without the two axes, which is simply-connected.

b) continuous differentiable if $r < 1$; thus $R$ is the interior of the unit circle, and is simply-connected.

c) continuously differentiable if $r > 1$; thus $R$ is the exterior of the unit circle, and is not simply-connected.

d) continuously differentiable if $r \neq 0$; thus $R$ is the plane with the origin removed, and is not simply-connected.

e) continuously differentiable if $r \neq 0$; same as (d).

## 4H. Multiply-connected Regions

**4H-1** a) 0; 0 b) 2; $4\pi$ c) $-1$; $-2\pi$ d) $-2$; $-4\pi$

**4H-2** In each case, the winding number about each of the points is given, then the value of the line integral of $\mathbf{F}$ around the curve.

a) $(1,-1,1)$; $2 - \sqrt{2} + \sqrt{3}$
b) $(-1,0,1)$; $-2 + \sqrt{3}$
c) $(-1,0,0)$; $-2$
d) $(-1,-2,1)$; $-2 - 2\sqrt{2} + \sqrt{3}$

MIT OpenCourseWare
http://ocw.mit.edu

18.02SC Multivariable Calculus
Fall 2010

For information about citing these materials or our Terms of Use, visit: http://ocw.mit.edu/terms.