**Massachusetts Institute of Technology**

*Chemistry 5.43* *February 21, 2007*

*Professor M. Movassaghi*

# *Practice Exam #1*

| | | | |
|---|---|---|---|
| Question 1a | ———/05 points | Question 1l | ———/05 points |
| Question 1b | ———/02 points | Question 1m | ———/05 points |
| Question 1c | ———/03 points | Question 2a | ———/05 points |
| Question 1d | ———/05 points | Question 2b | ———/05 points |
| Question 1e | ———/10 points | Question 2c | ———/06 points |
| Question 1f | ———/05 points | Question 2d | ———/06 points |
| Question 1g | ———/03 points | Question 2e | ———/05 points |
| Question 1h | ———/07 points | Question 2f | ———/08 points |
| Question 1i | ———/05 points | | |
| Question 1j | ———/05 points | **Total** | **———/100 points** |
| Question 1k | ———/05 points | | |

NAME: _____

Signature: _____

T.A.: _____

**There are 5 pages (2-6) of questions in this exam.**

## Question 1.

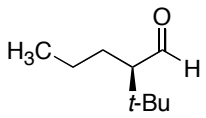

**Consider the following reaction:**

**A**
(optically pure)

$\xrightarrow[\text{THF, –78 °C}]{\text{PhMgBr}}$

**B**

**C**

**1a) Provide the structure of the two principal addition products, clearly indicating stereochemistry, and assign the Cahn-Ingold-Prelog configuration to each stereocenter of the starting material A and products B and C.**

**1b) Indicate whether each product is a chiral or an achiral compound.**

**B** ☐ **C** ☐

**1c) What is the isomeric relationship between the products B and C (i.e. constitutional isomers, enantiomers, or diastereomers).**

☐

**1d) Do you expect the products to be formed in equal or unequal amounts.**

☐

**1e) Explain your answer to 1d using clear and informative drawings.**

## Question 1 (continued).

**1f) Provide the topological relationship (homotopic, enantiotopic, diastereotopic) between the two faces of the carbonyl group of aldehyde A.**

**1g) Do you expect the addition of the nucleophile to the carbonyl group of aldehyde A to occur: (circle one)**

**faster onto the *re*-face than the *si*-face.**

**faster onto the *si*-face than the *re*-face.**

**with equal rate to both faces.**

**1h) Describe two methods for determining the stereoselectivity of the reaction outlined in question 1a (after workup and isolation of the crude product mixture).**

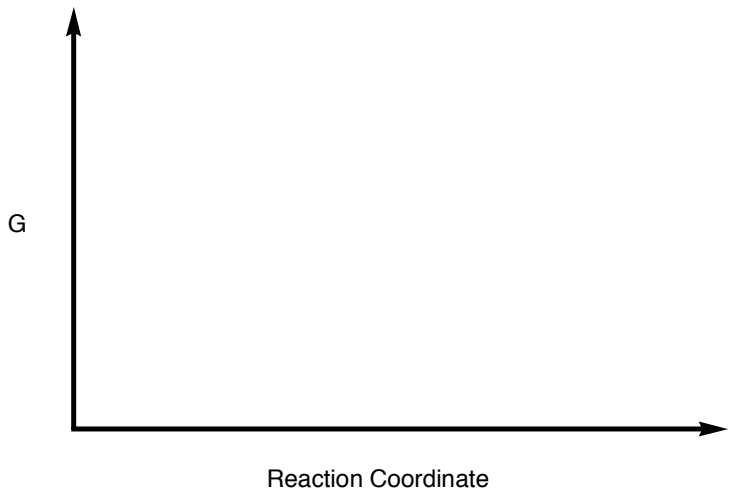

**1i) Provide a detailed reaction coordinate diagram consistent with your answer to question 1d; include as much detail as possible.**

## Question 1 (continued).

**1j) Describe two methods for determining the enatiomeric excess of the product B in your answer to question 1a.**

**1k) Consider an experiment similar to that described in question 1a with the exception that a racemic sample of aldehyde A is used. In addition to products B and C, what two other products do you expect to isolate; provide the structure of these compounds, clearly indicating stereochemistry, and assign the Cahn-Ingold-Prelog configuration to each stereocenter.**

**D** **E**

**1l) What is the isomeric relationship between the following pair of compounds (be consistent with you answers to questions 1a and 1k):**

**D and B:**

**D and C:**

**E and B:**

**E and C:**

**1m) Describe the expected ratio of products B, C, D, and E in the experiment described in 1k.**

## Question 2.

**Consider the two mechanisms illustrated below for the hydrolysis of ester F by one equivalent of water:**

**Mechanism 1:**

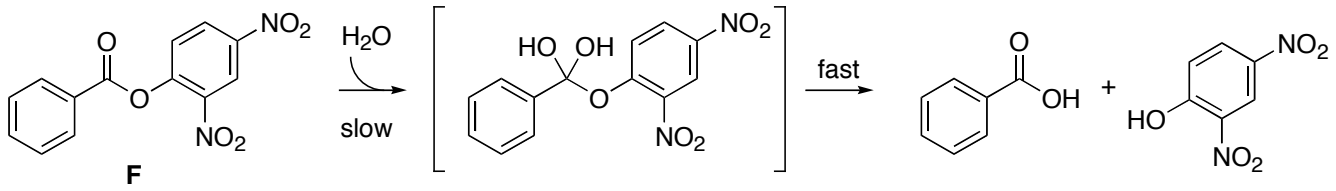


**Mechanism 2:**

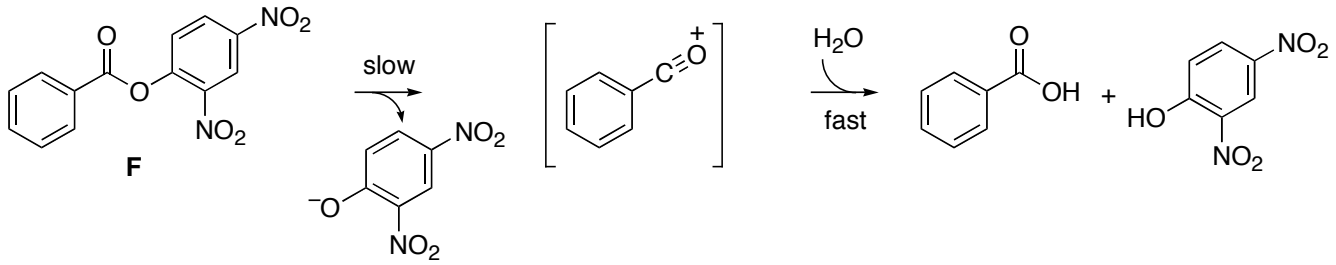


**2a) Propose a rate law that would be expected for each scenario:**

**Mechanism 1:**

**Mechanism 2:**

**2b) Describe how the rate laws could be used to distinguish between these two mechanisms.**

**2c)**

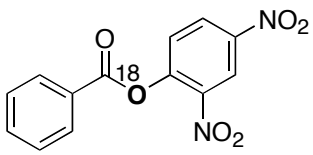

**Consider the experiment where the isotopically labeled substrate F-$^{18}$O is used. Observation of a 1° KIE is most consistent with which of the two mechanisms described above. Breifly explain your answer.**

**F-$^{18}$O**

## Question 2 (continued).

**2d) For scenario 1, assumming a late transition state, provide a drawing and a detailed description of the transition state, based on the Hammond Postulate.**

**2e)**

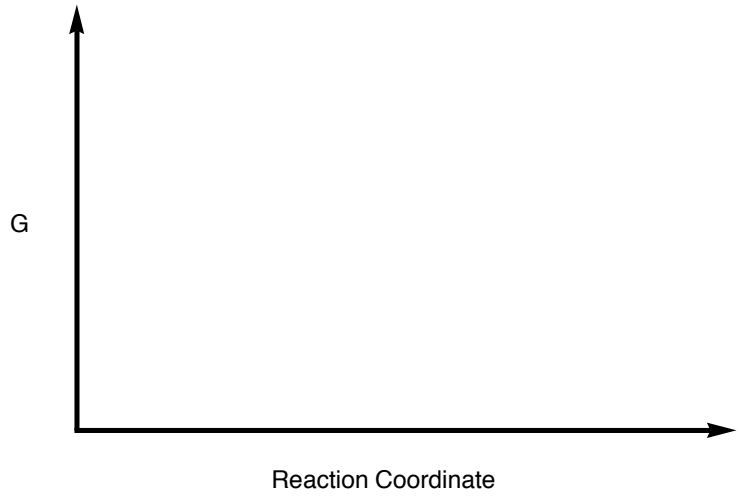

**In mechanism 1 we assumed the first step is rate-determining. Provide a detailed reaction coordinate diagram consistent with this scenario; include as much detail as possible.**

**2f) Assume for the moment that it is not known which step of Mechanism 1 is rate-determining. Consider an experiment conducted using $^{18}OH_2$ (oxygen-18 labeled water) and stopped prior to complete hydrolysis of the starting ester F. How would analysis of the recovered ester F from this experiment distinguish which of the two steps in Mechanism 1 is rate-determining. Breifly describe your reasoning and the method(s) you would use for this analysis.**

(scrap paper)
**this page will not be graded**

(scrap paper)
**this page will not be graded**